The answer was 5 legs.

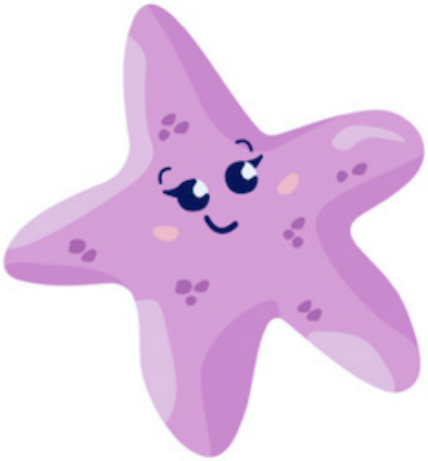

?

How many starfish?

1 starfish

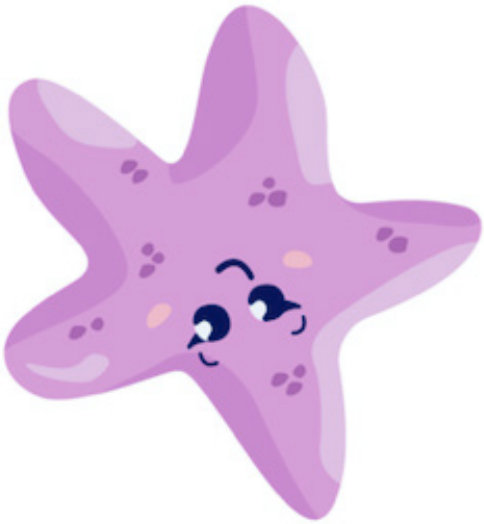

The answer was 10 legs.

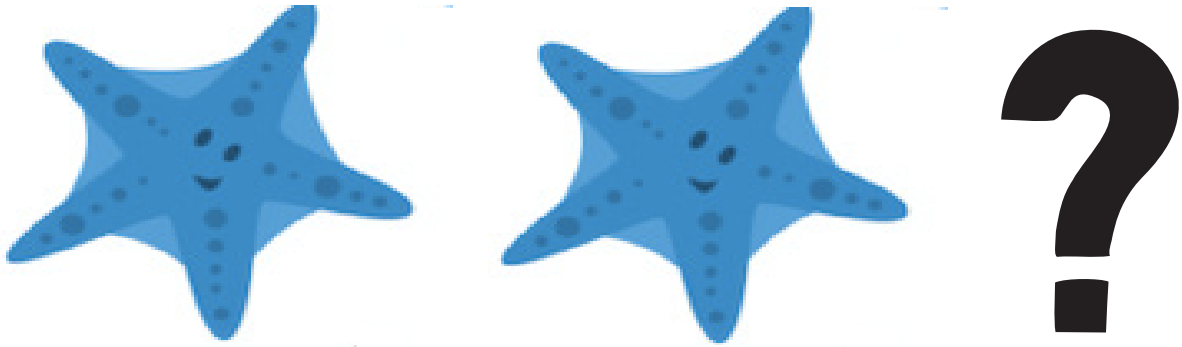

How many starfish?

2 starfish

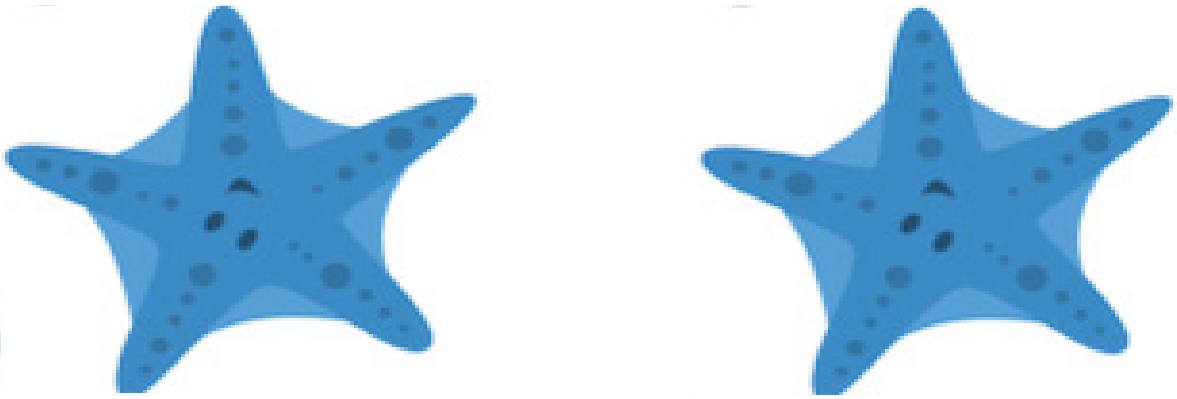

The answer was 15 legs.

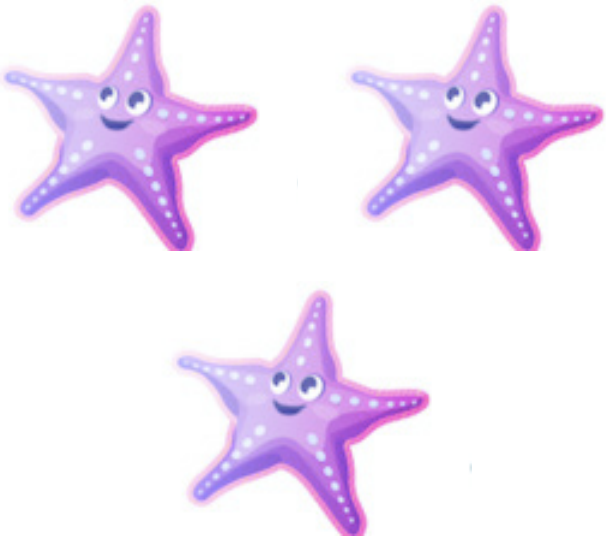

?

How many starfish?

3 starfish

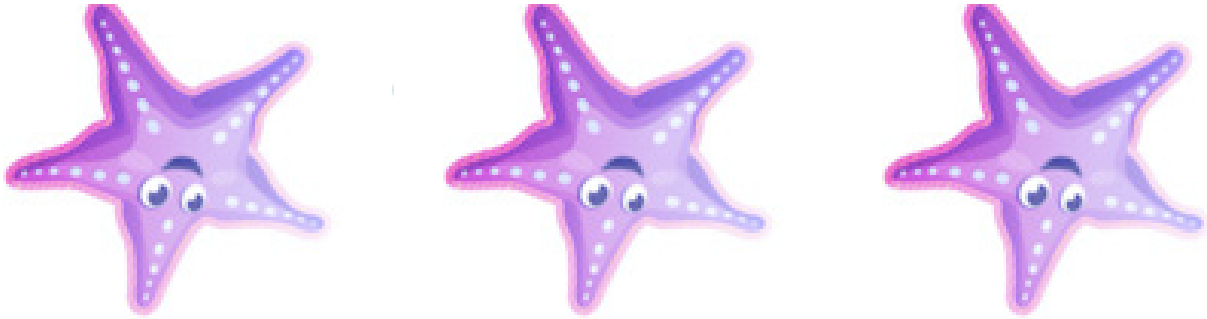

The answer was 20 legs.

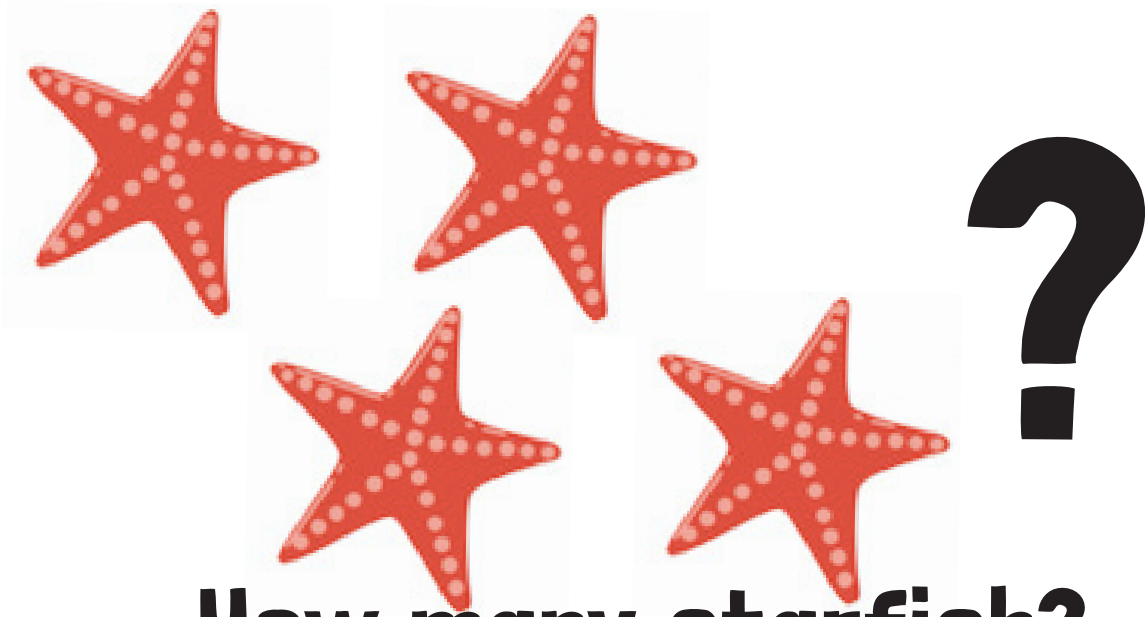

How many starfish?

4 starfish

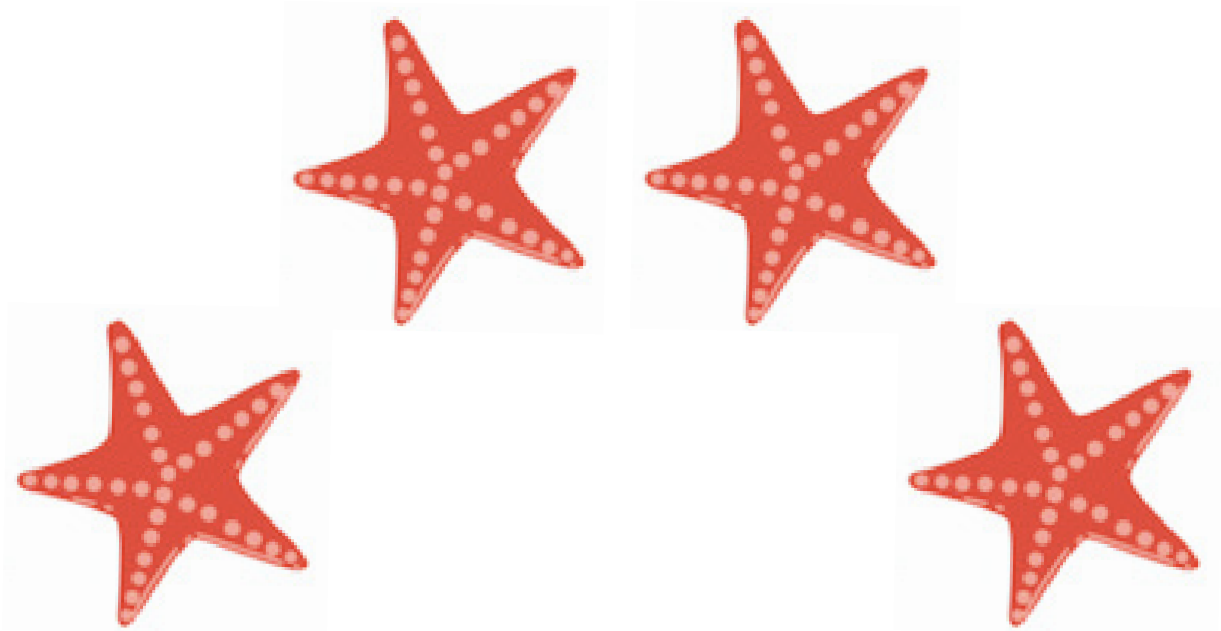

The answer was 25 legs.

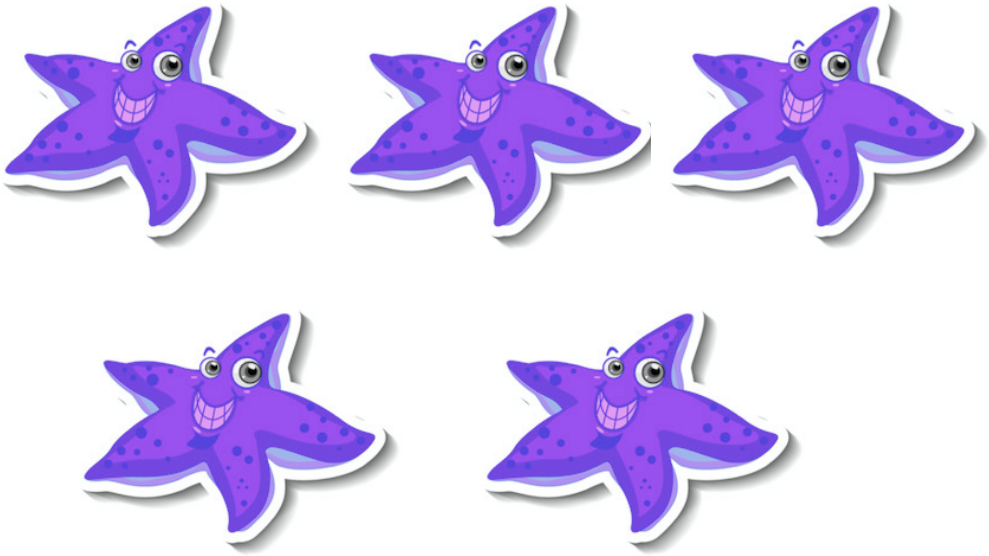

?

How many starfish?

5 starfish

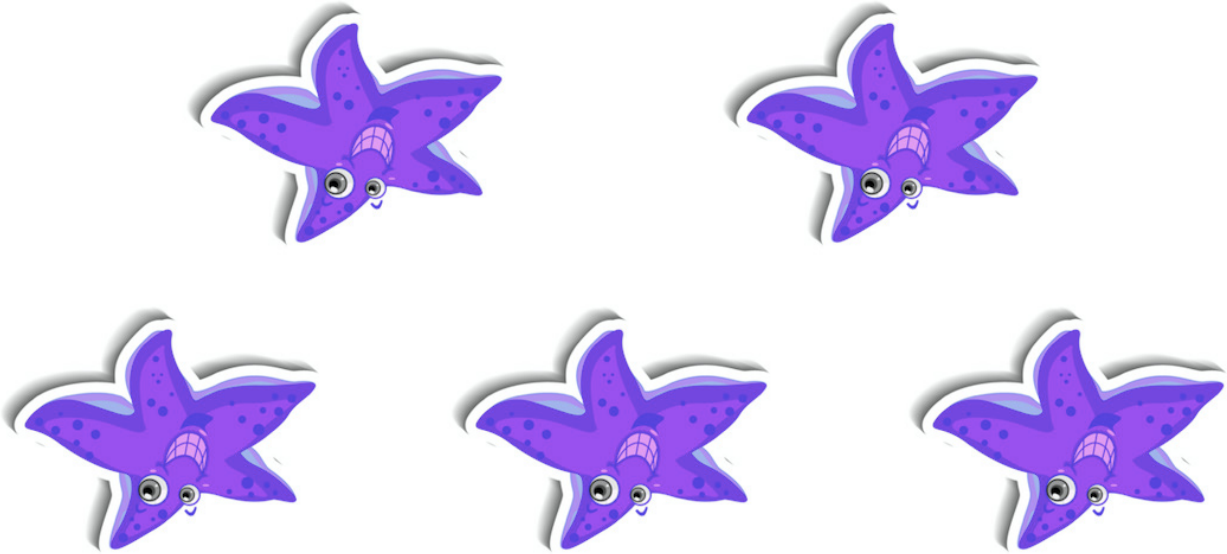

The answer was 30 legs.

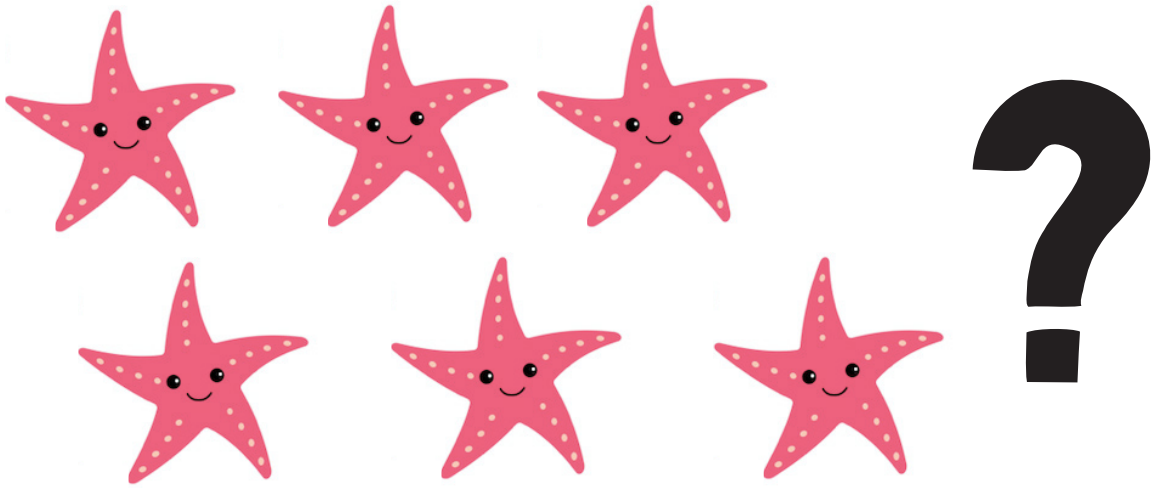

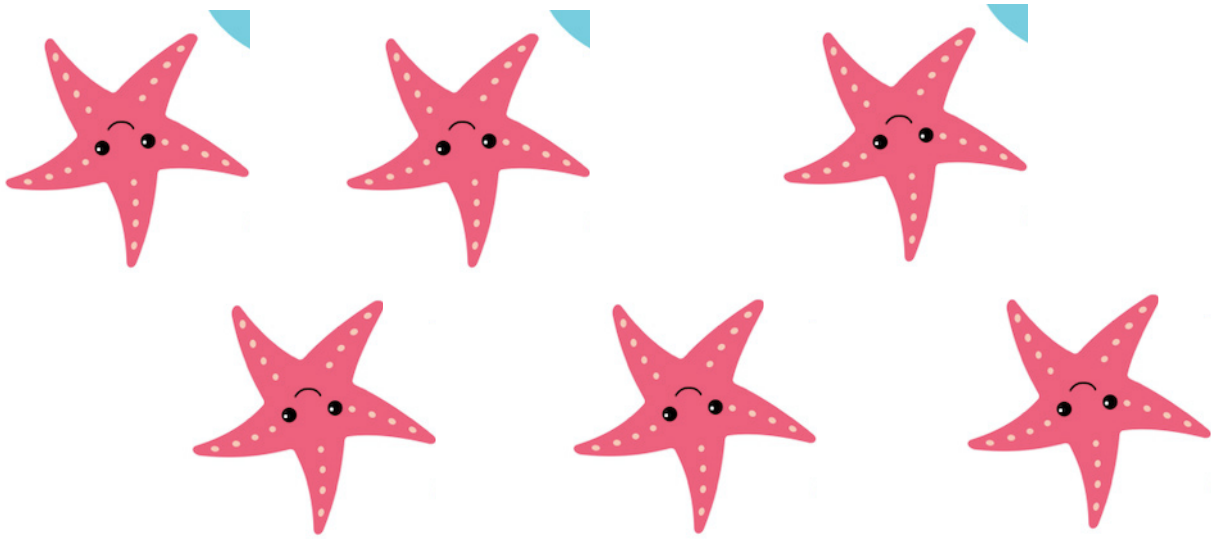

How many starfish?

6 starfish

The answer was 35 legs.

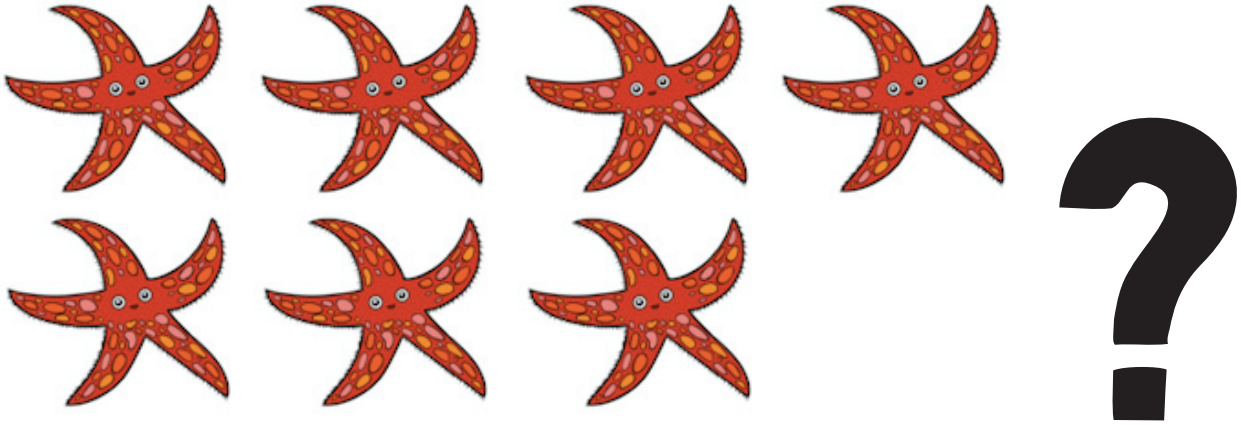

How many starfish?

7 starfish

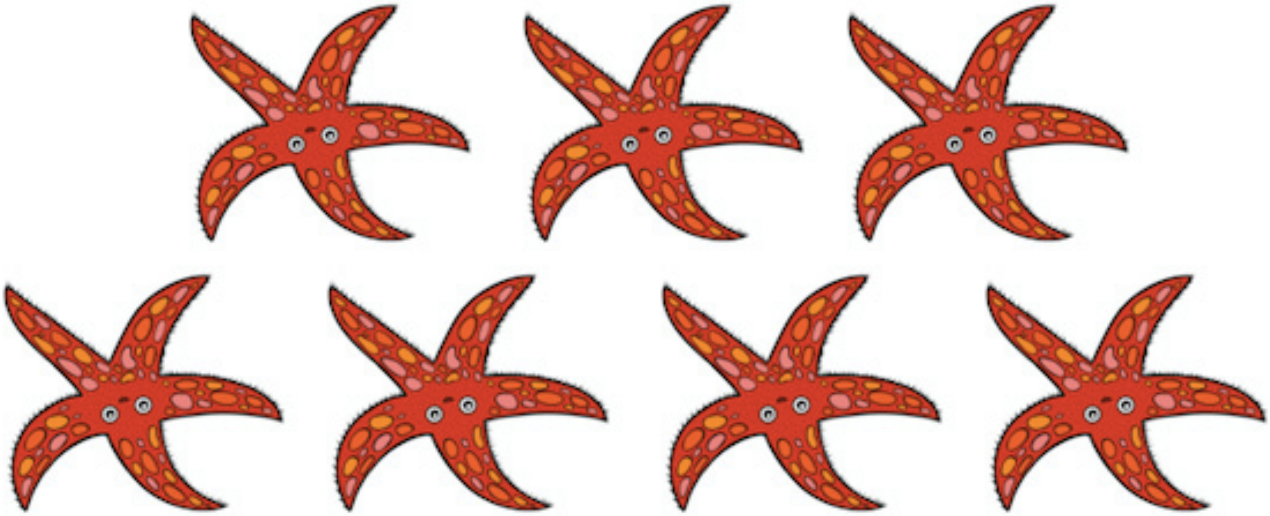

The answer was 40 legs.

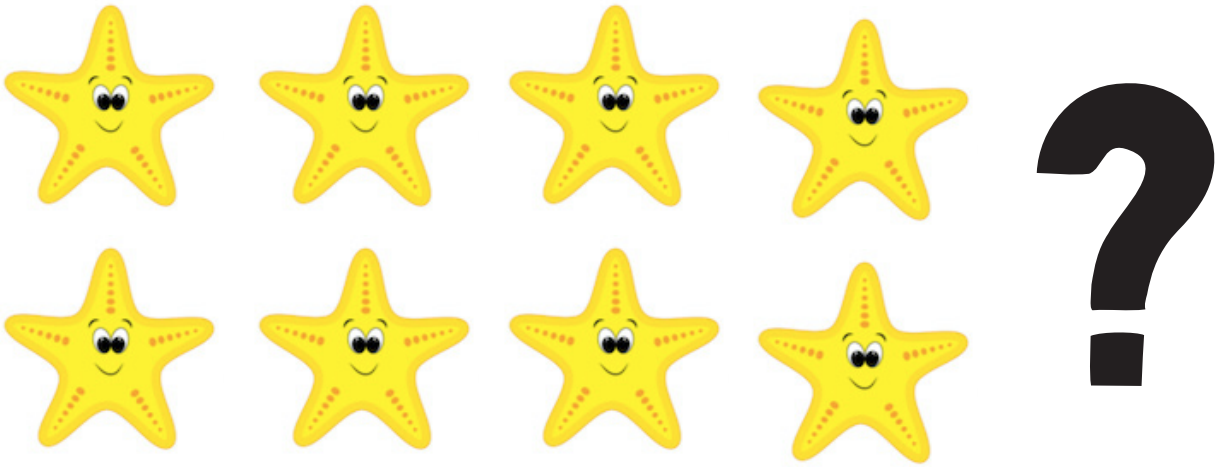

How many starfish?

8 starfish

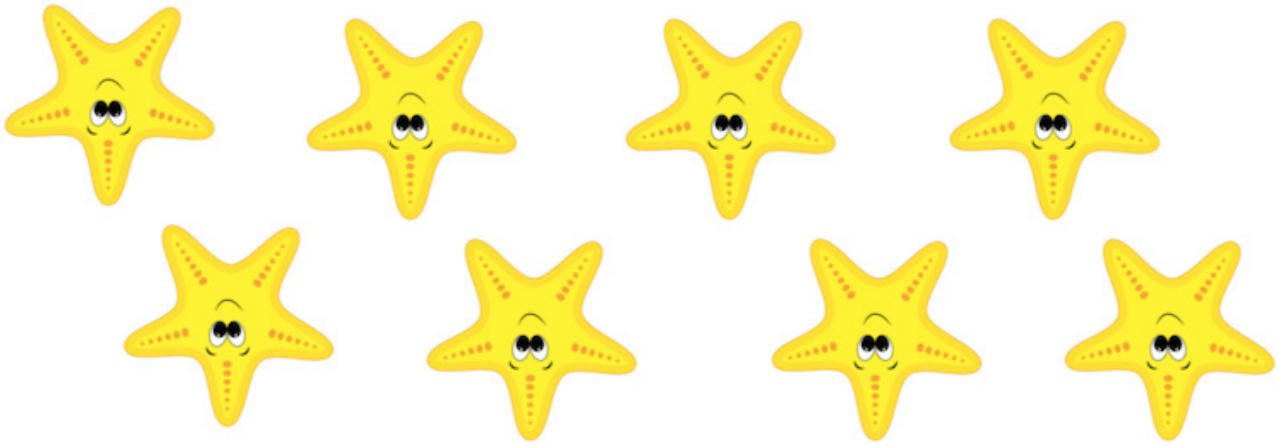

The answer was 45 legs.

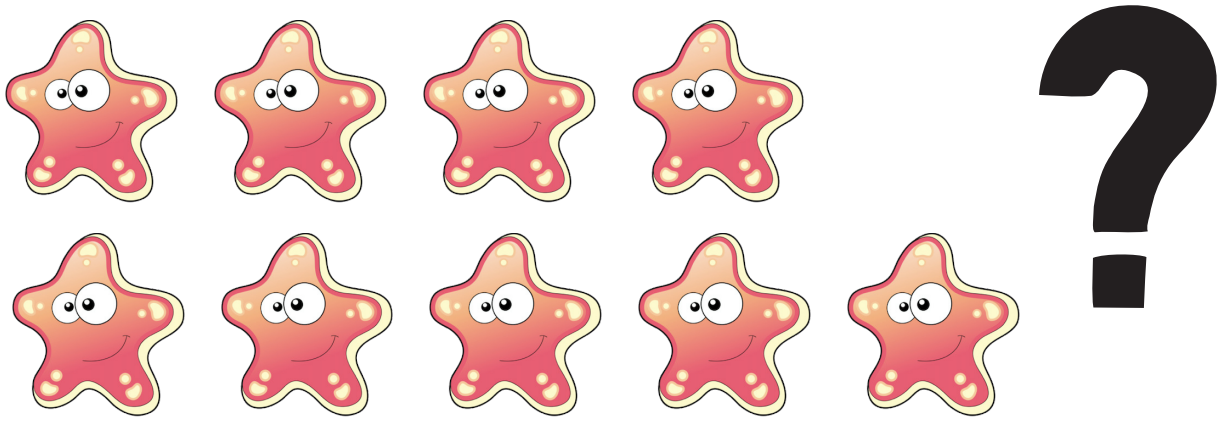

How many starfish?

9 starfish

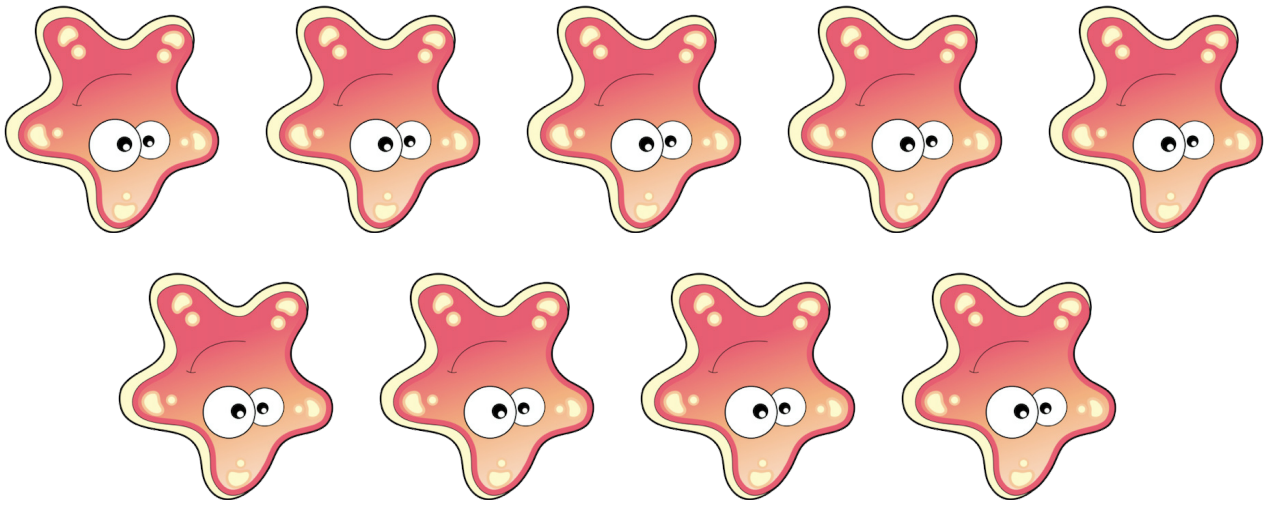

The answer was 50 legs.

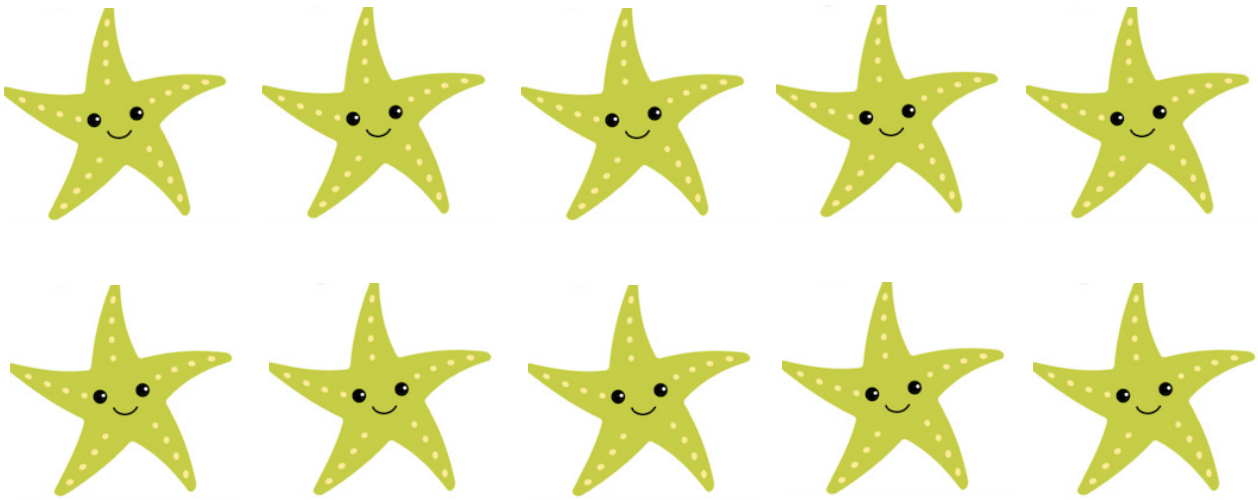

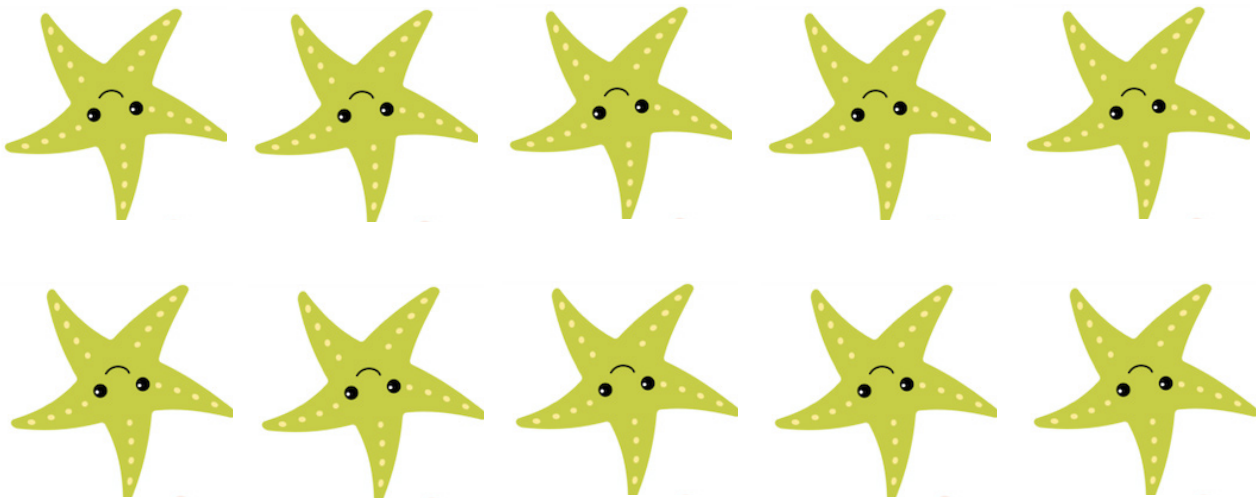

How many starfish?

10 starfish