The answer was 6 legs.

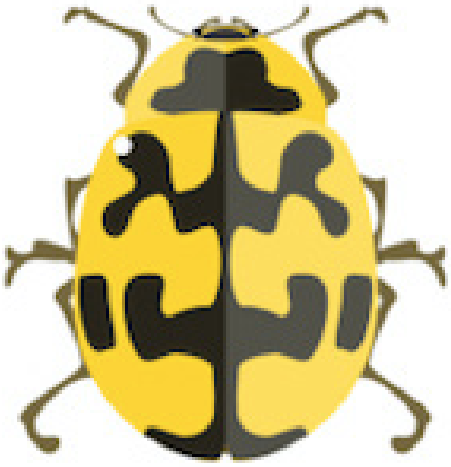

?

How many beetles?

1 beetle

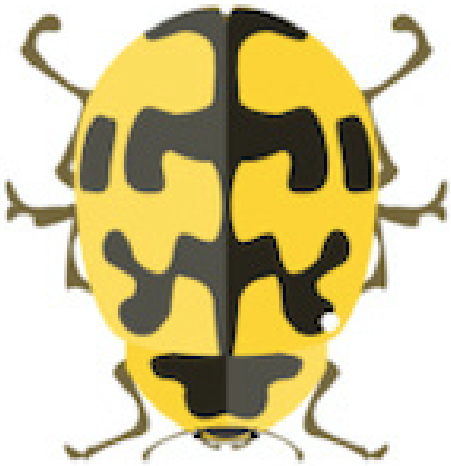

The answer was 12 legs.

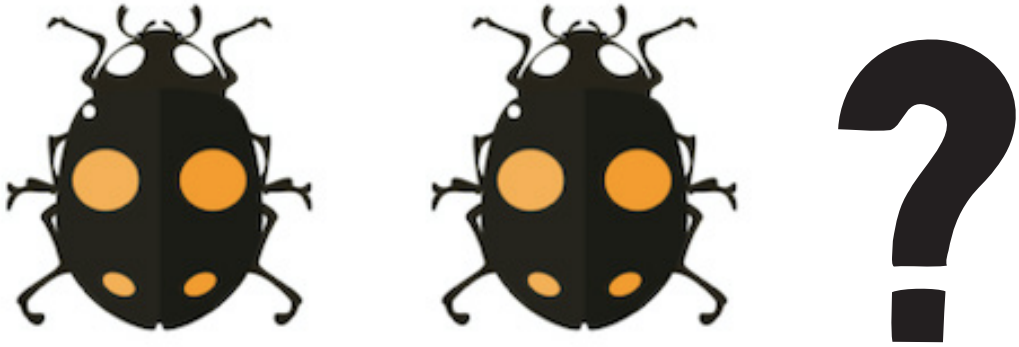

How many beetles?

2 beetles

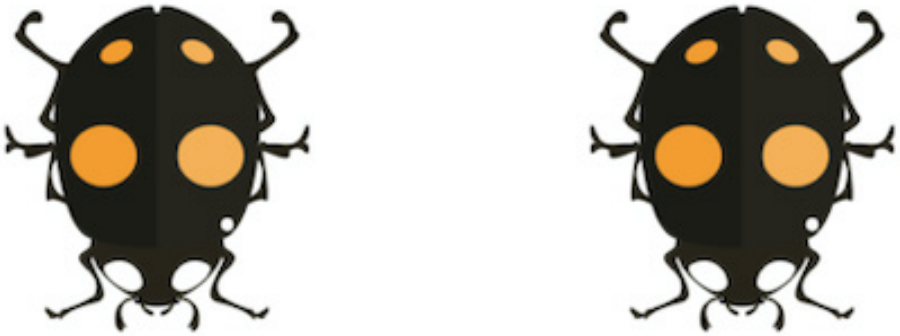

The answer was 18 legs.

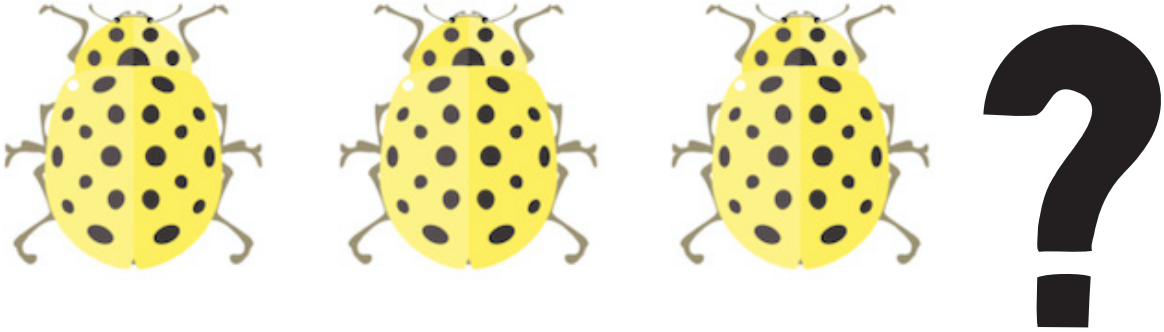

How many beetles?

3 beetles

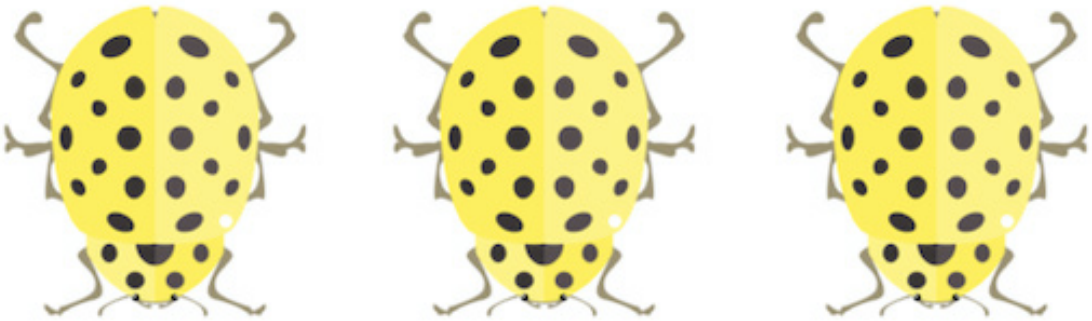

The answer was 24 legs.

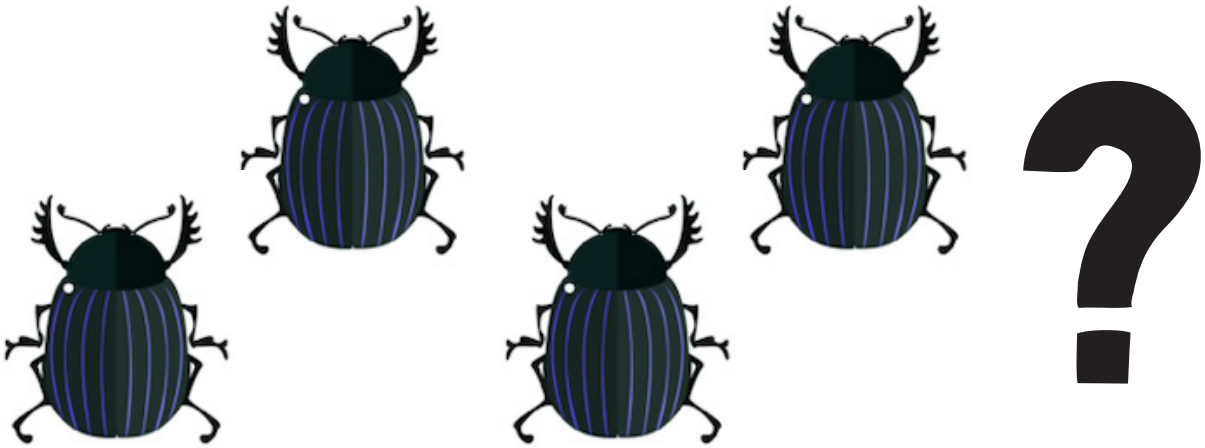

How many beetles?

4 beetles

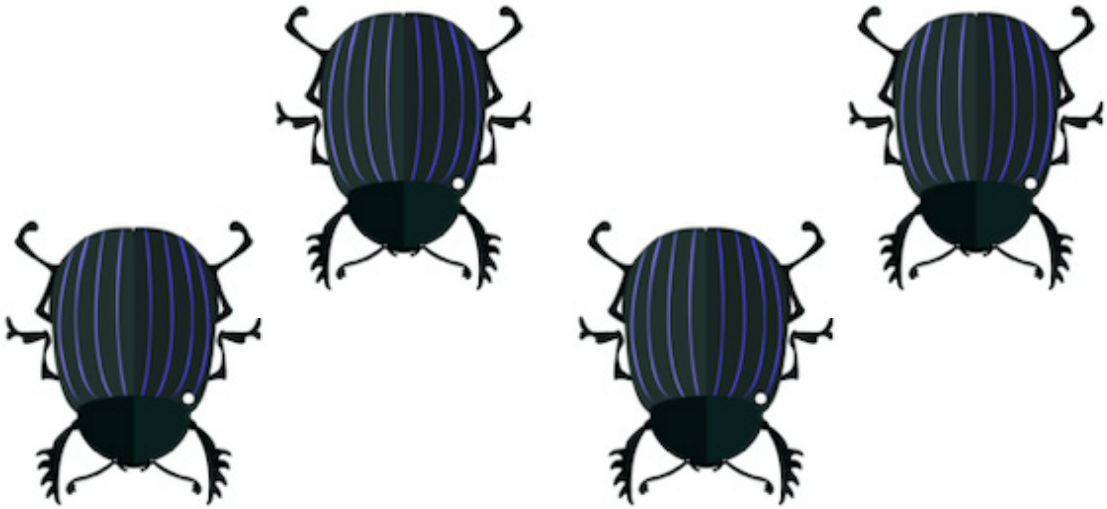

The answer was 30 legs.

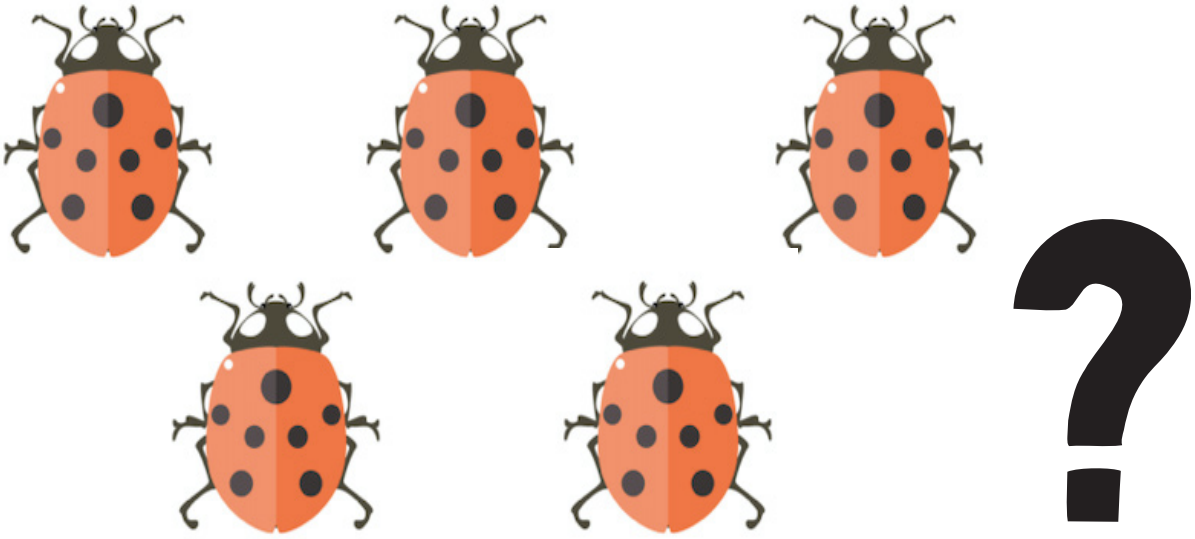

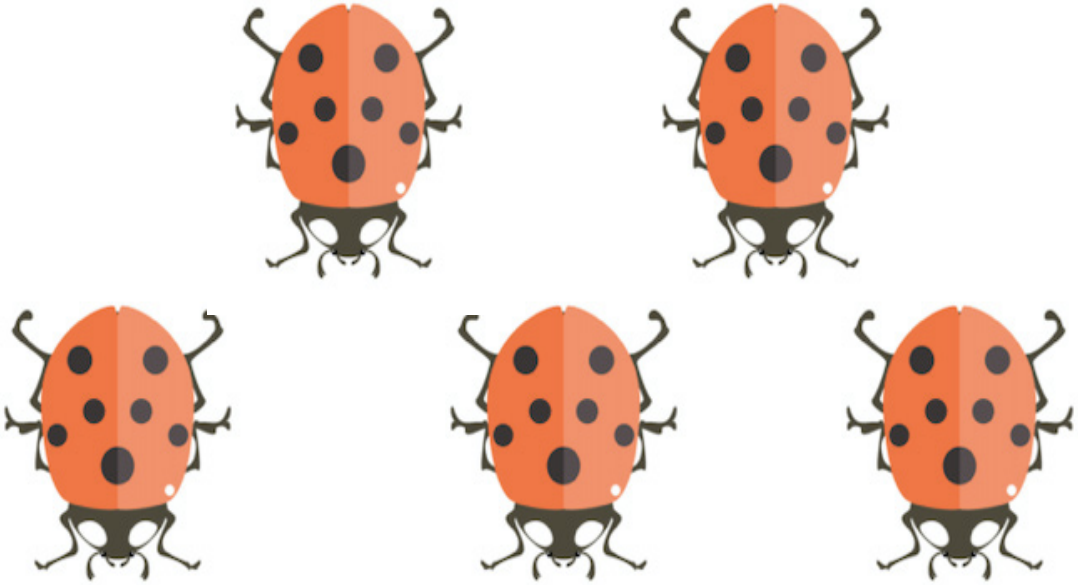

?

How many beetles?

5 beetles

The answer was 36 legs.

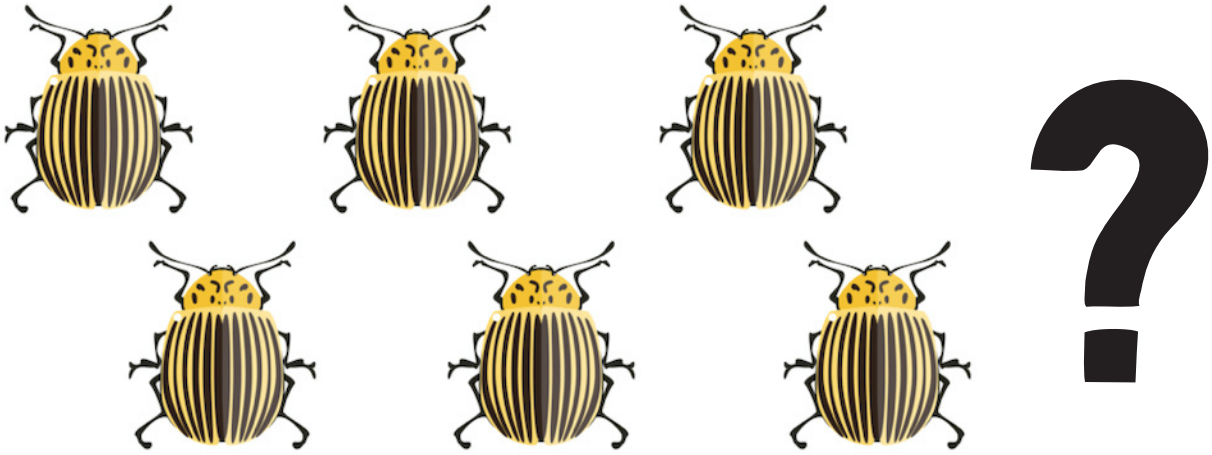

How many beetles?

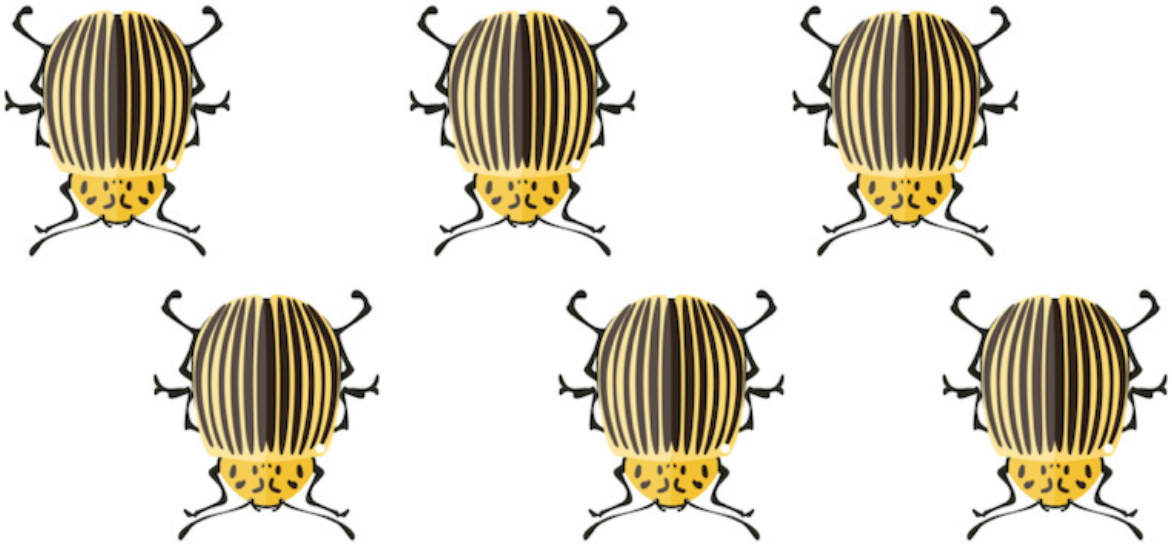

6 beetles

The answer was 42 legs.

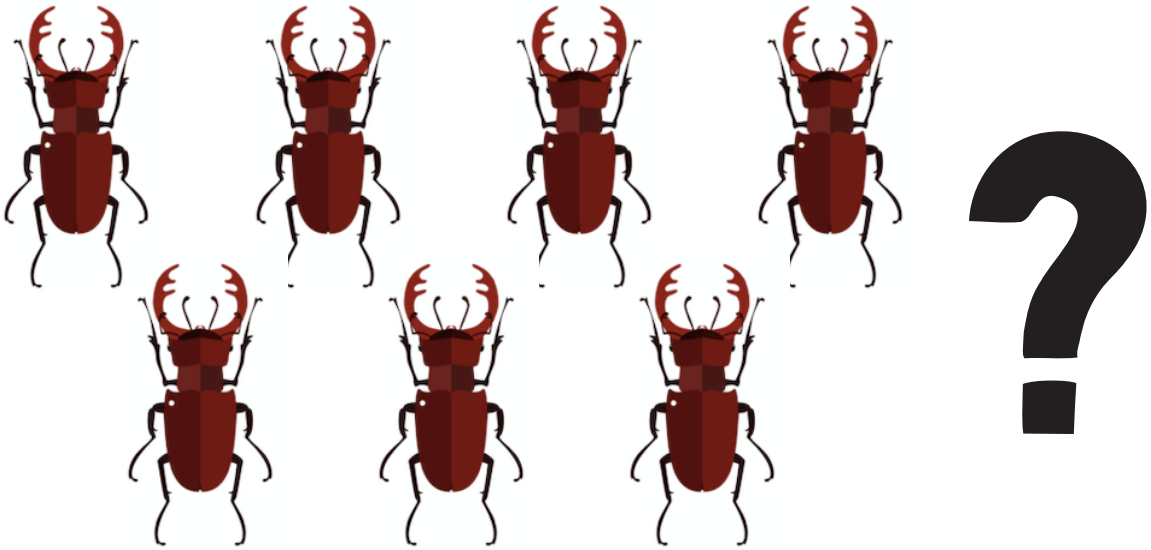

How many beetles?

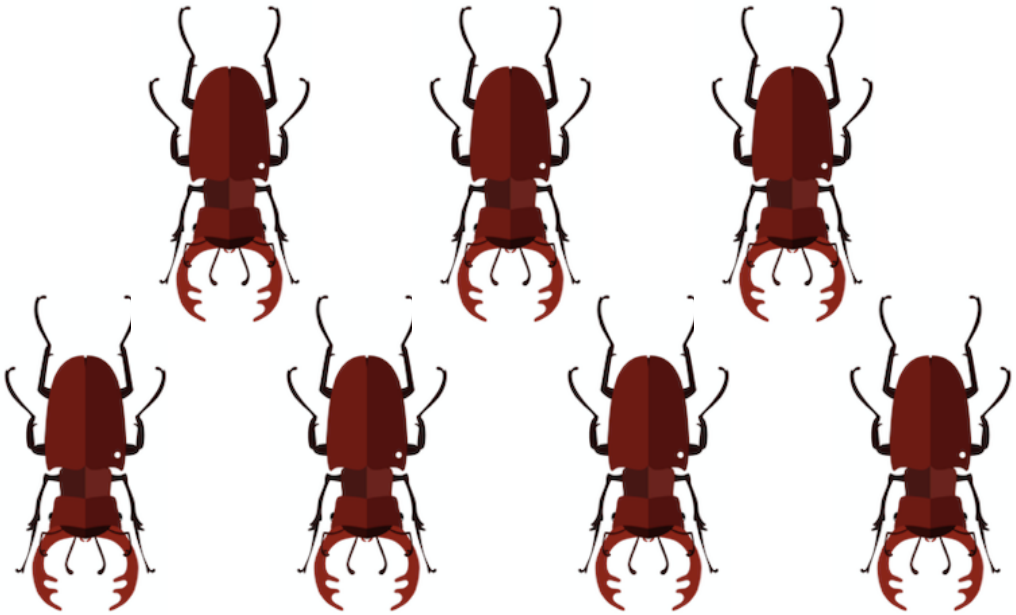

7 beetles

The answer was 48 legs.

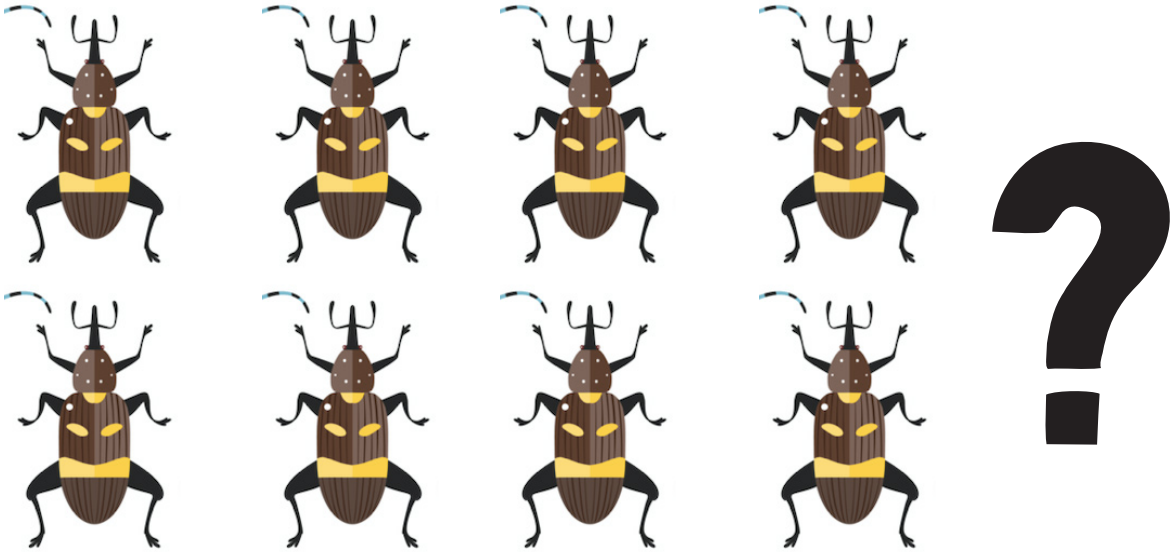

How many beetles?

8 beetles

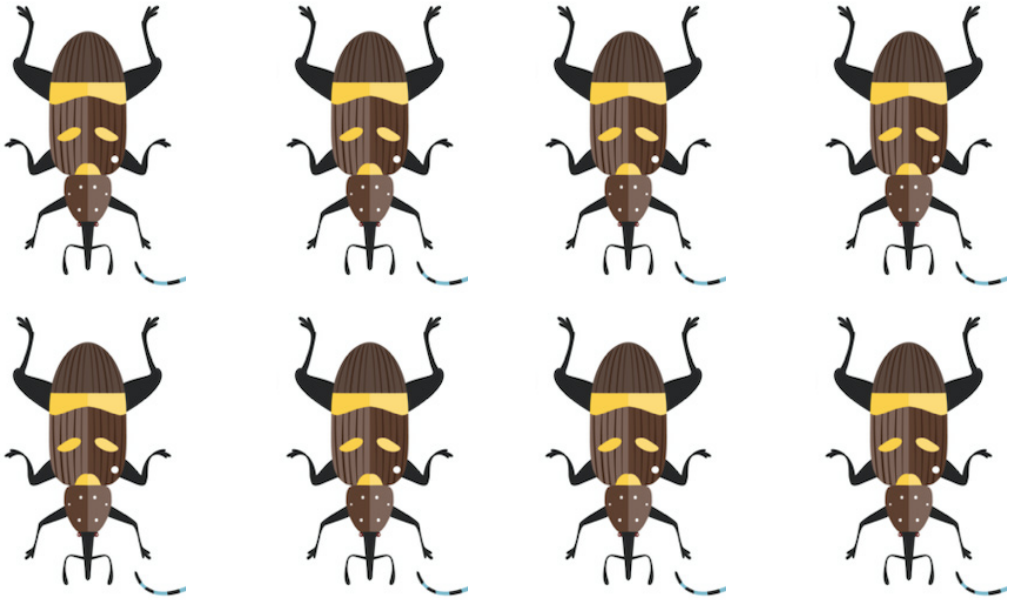

The answer was 54 legs.

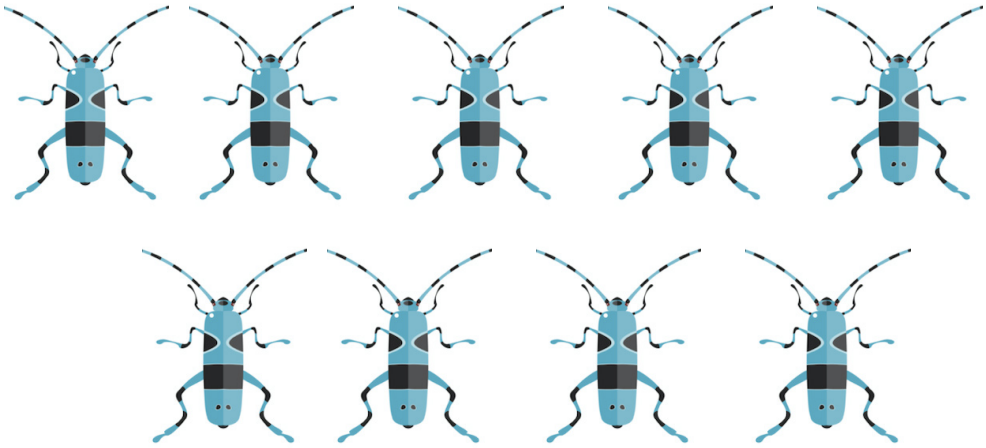

?

How many beetles?

---

9 beetles

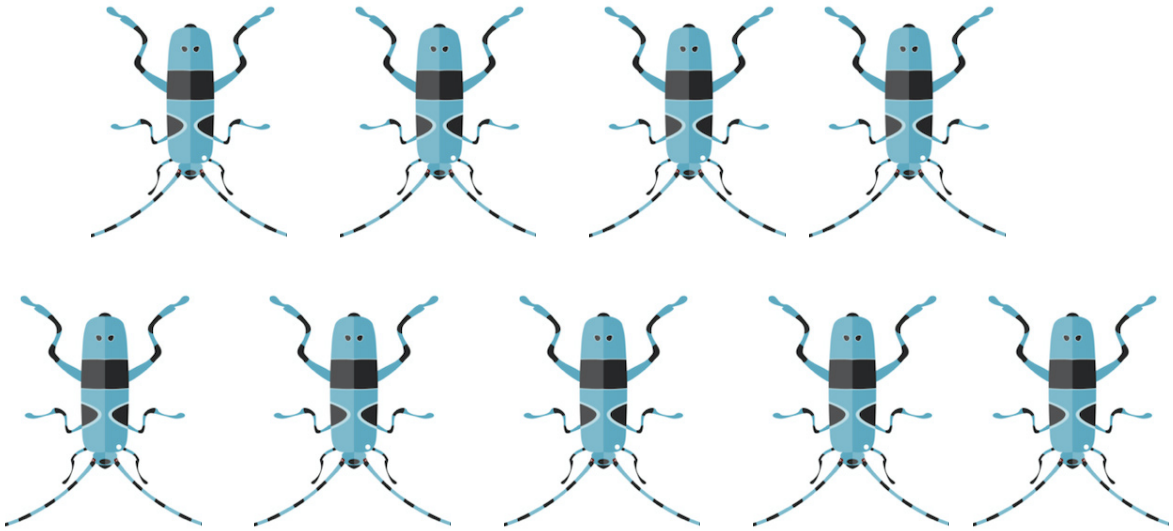

The answer was 60 legs.

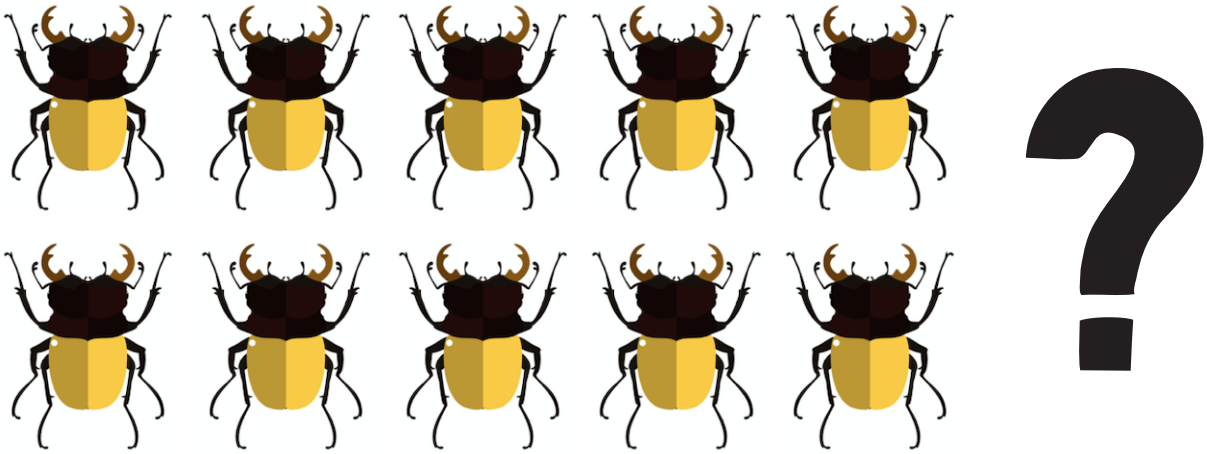

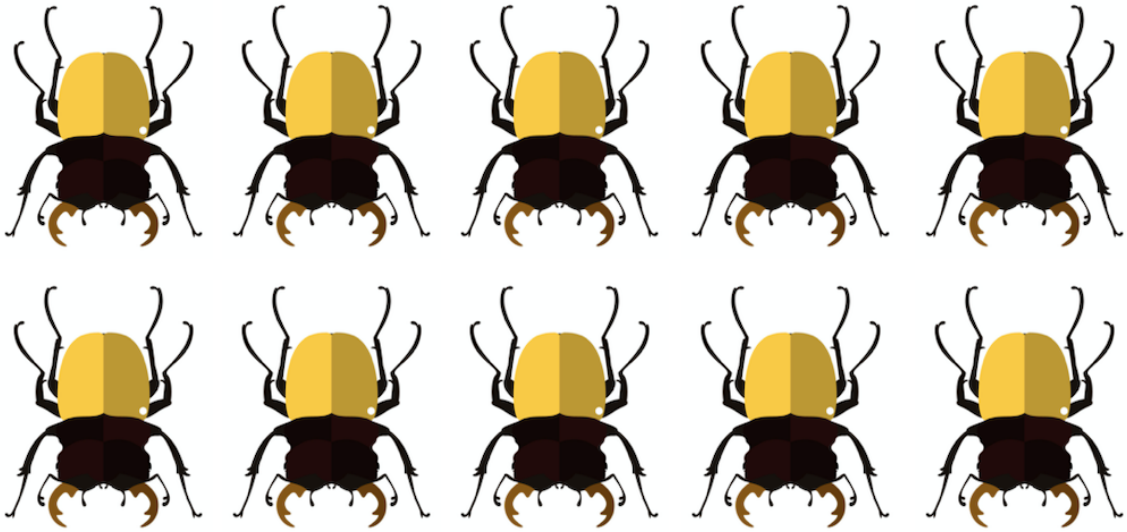

How many beetles?

10 beetles