Maze:Making 16

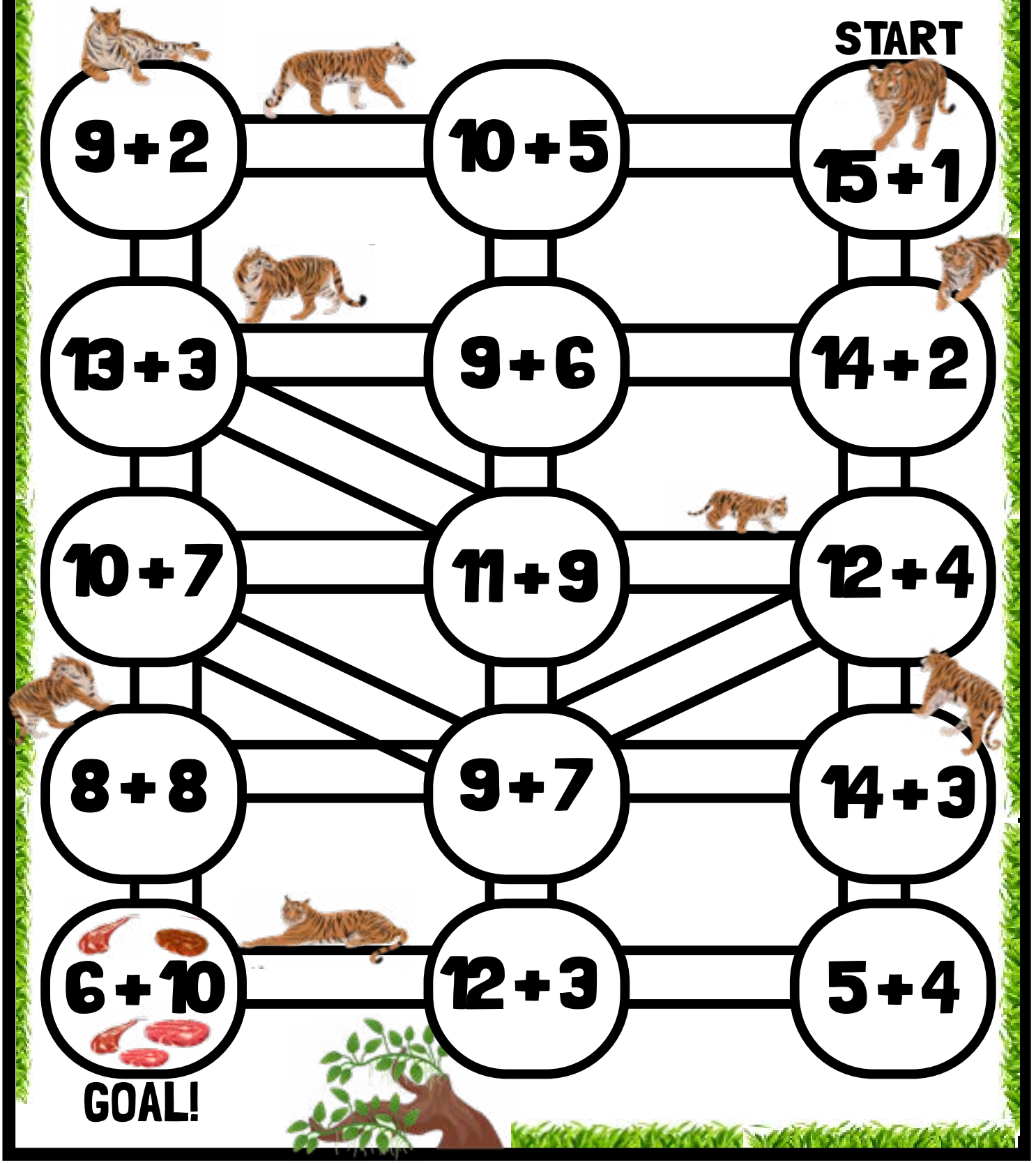

Instruction: Work your way through the maze and find the expressions that make 16.

Maze:Making 16

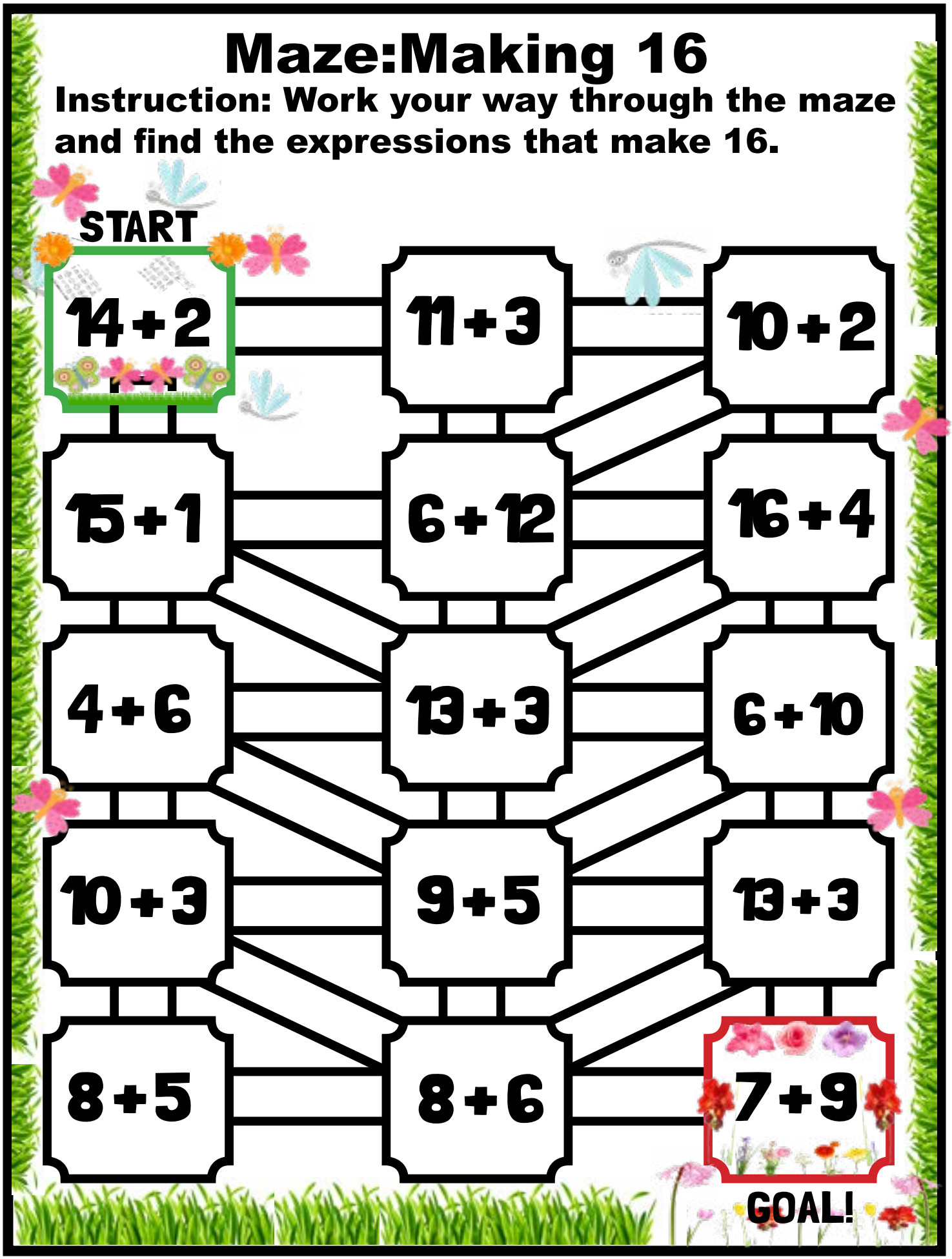

Instruction: Work your way through the maze and find the expressions that make 16.

Maze:Making 16

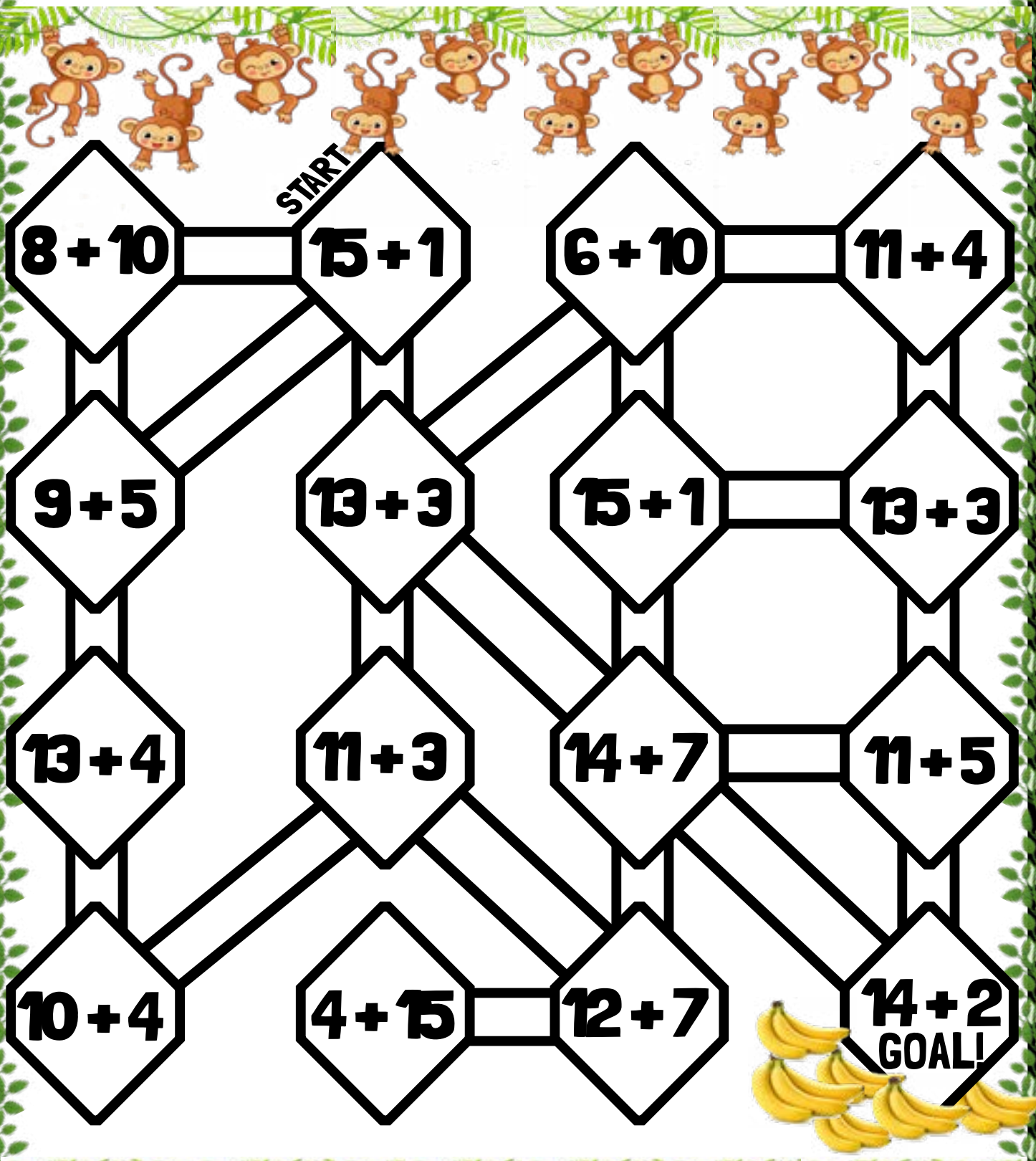

Instruction: Work your way through the maze and find the expressions that make 16.

Maze:Making 16

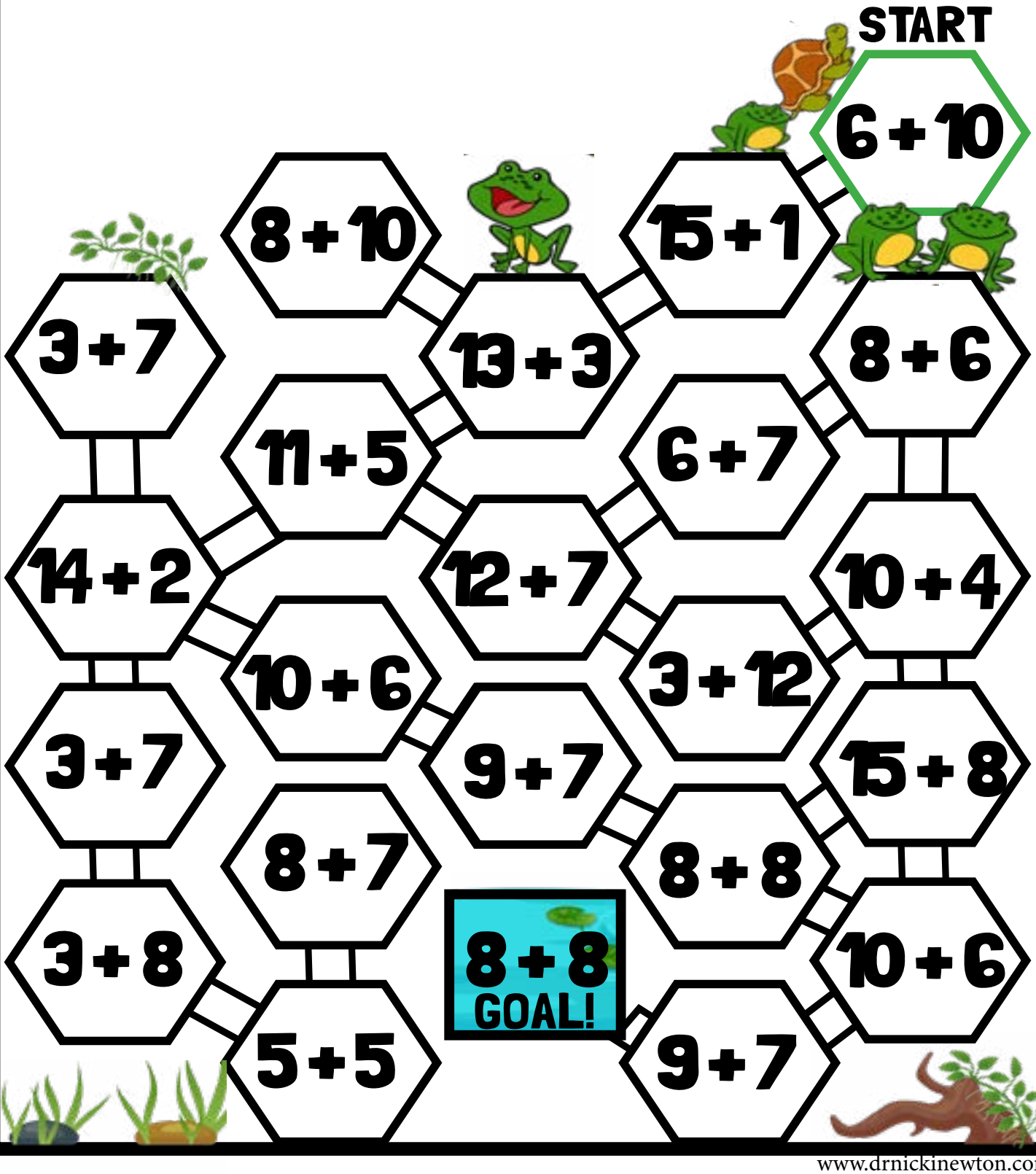

Instruction: Work your way through the maze and find the expressions that make 16.

Maze:Making 16

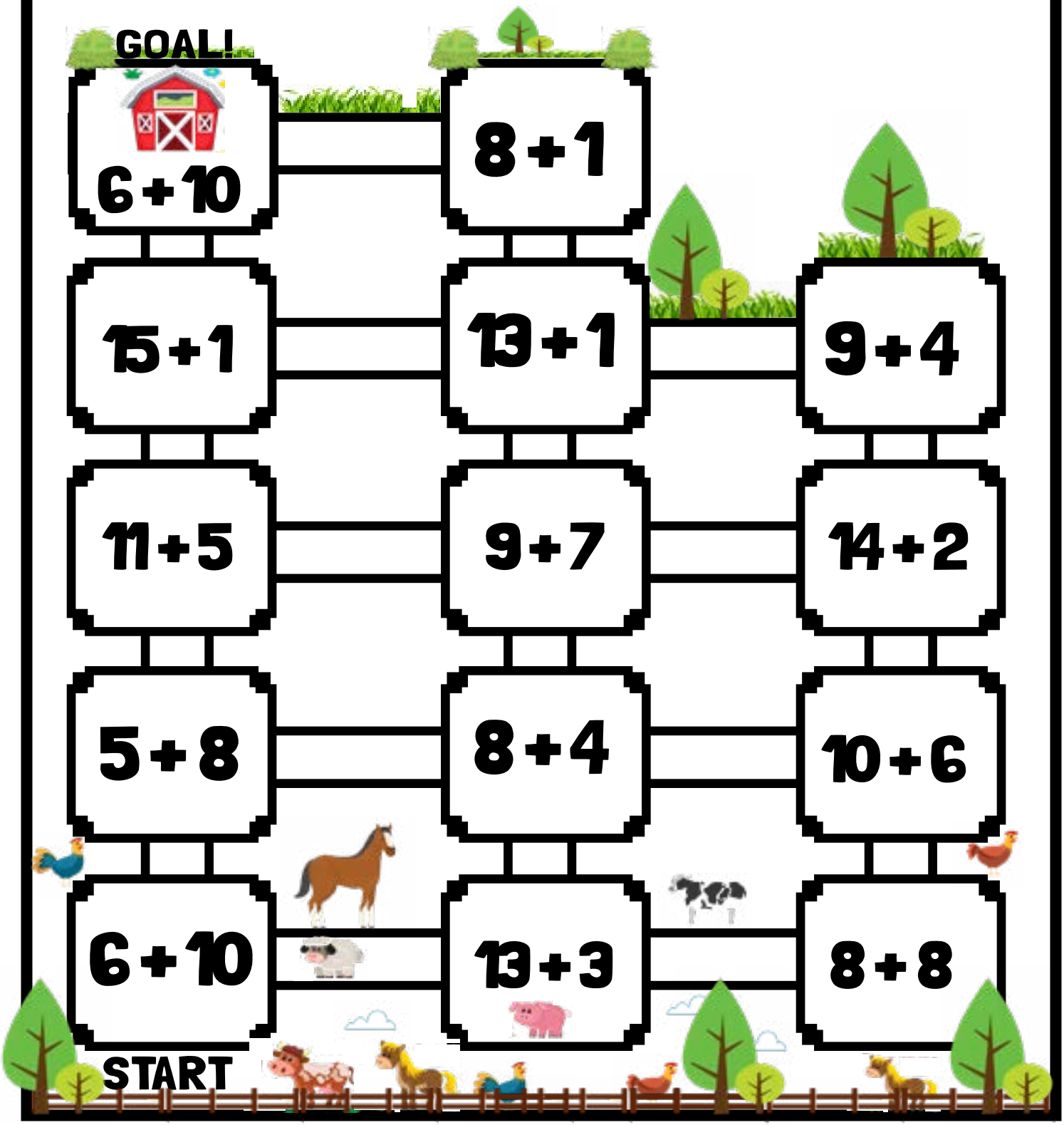

Instruction: Work your way through the maze and find the expressions that make 16.