


# Maze: Making 20

Instructions: Work your way through the maze and find the expressions that Make 20.


$$8 + 12$$

$$13 + 7$$

$$1 + 19$$

$$10 + 10$$

$$6 + 14$$

$$9 + 7$$

$$20 + 0$$

$$10 + 8$$

$$15 + 1$$

$$18 + 2$$

$$2 + 15$$

$$17 + 2$$

$$5 + 15$$

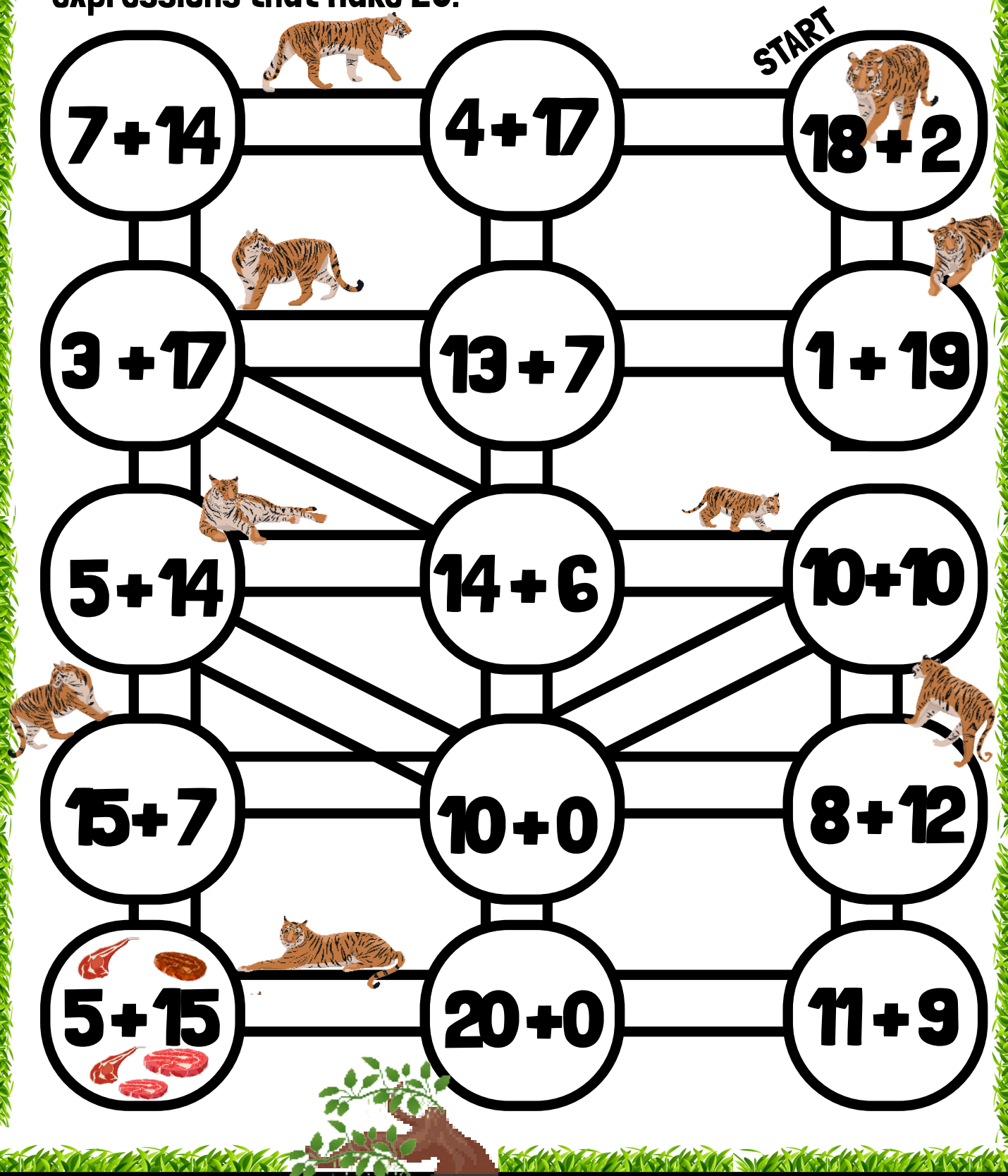
$$3 + 17$$


$$4 + 16$$

**GOAL!**

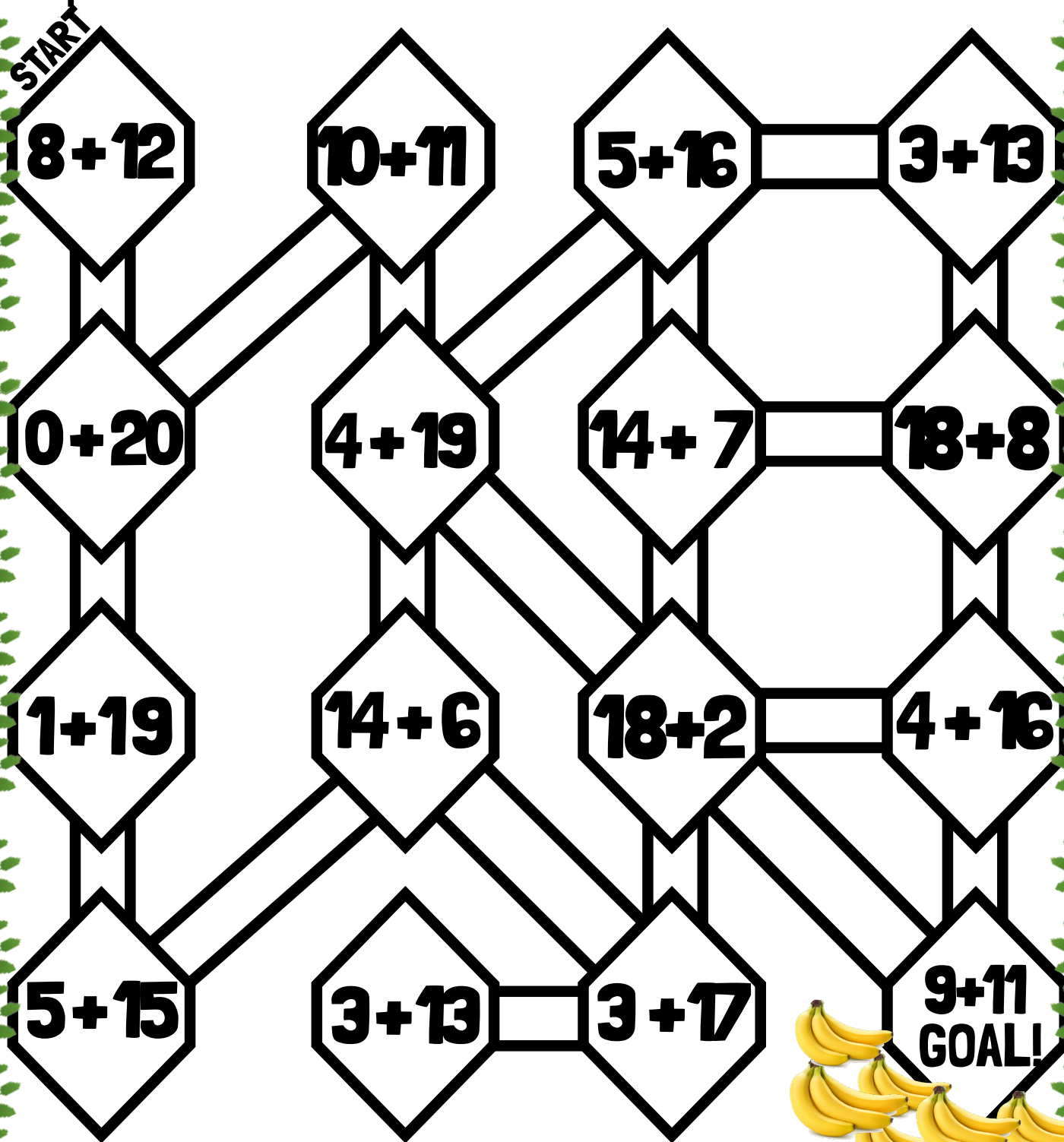
# Maze: Making 20

Instructions: Work your way through the maze and find the expressions that Make 20.



# Maze: Making 20

Instructions: Work your way through the maze and find the expressions that Make 20.






# Maze: Making 20

Instructions: Work your way through the maze and find the expressions that Make 20.



**START**  
 **$13 + 7$**



# Maze: Making 20

Instructions: Work your way through the maze and find the expressions that Make 20.

START

$2 + 20$

 $5 + 15$

$19 + 1$

$6 + 14$

$3 + 18$

$4 + 16$

$7 + 13$

$11 + 6$

$0 + 20$

$10 + 10$

$5 + 14$

$3 + 17$

$2 + 18$

$8 + 12$

START