HUNDRED GRID PUZZLES

Finding more and less

89	11	13
38	23	41
33	59	76
51	41	34

HUNDRED GRID PUZZLES

Finding more and less

25	34	79
51	53	89
46	68	88
31	22	87

HUNDRED GRID PUZZLES

Finding more and less

14	21	79
11	54	36
87	65	51
56	23	17

HUNDRED GRID PUZZLES

Finding more and less

87	26	17
56	19	55
43	32	59
13	34	76

HUNDRED GRID PUZZLES

Finding more and less

51	78	89
32	29	54
21	76	23
72	56	33

Finding more and less flashcard

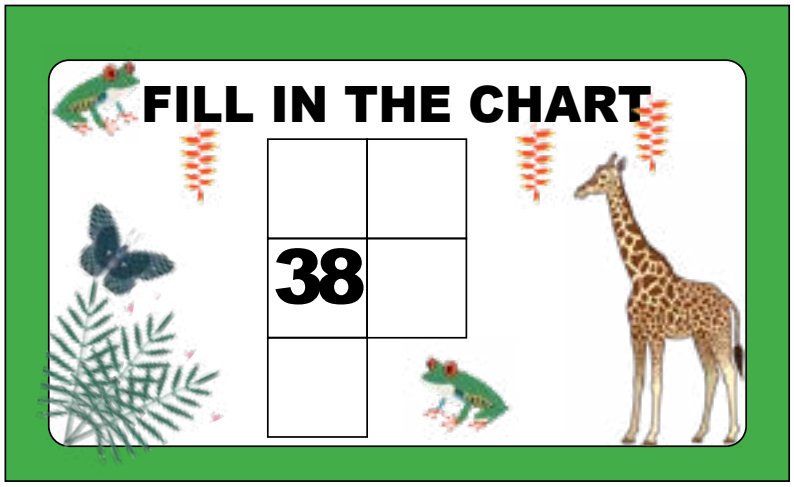

FILL IN THE CHART

89	

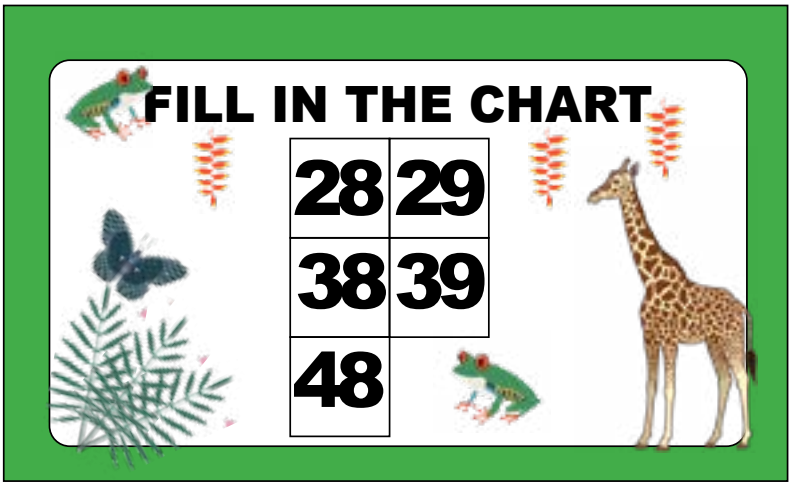

FILL IN THE CHART

79	80
89	90
99	

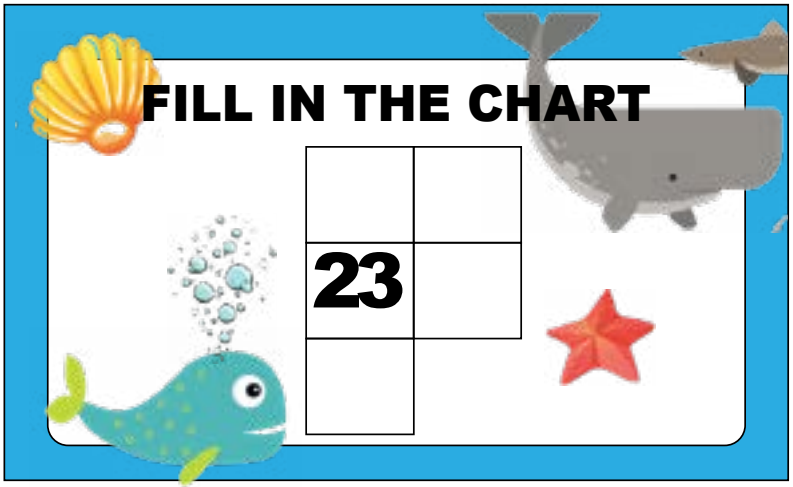

FILL IN THE CHART

11	

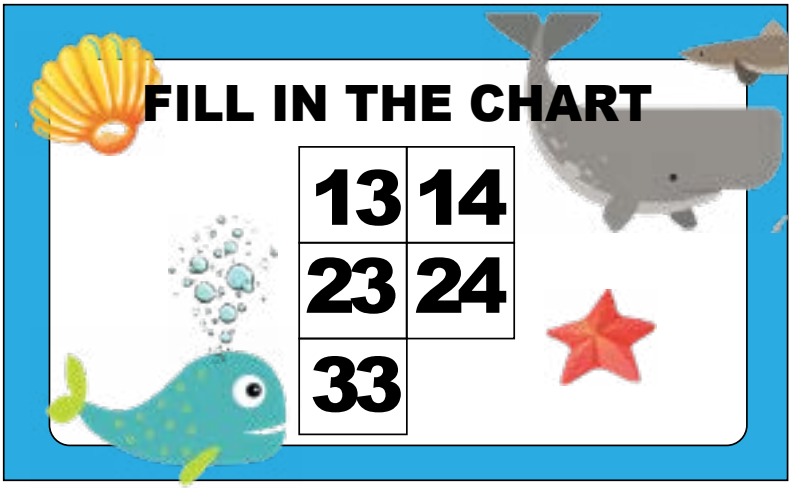

FILL IN THE CHART

1	2
11	12
21	

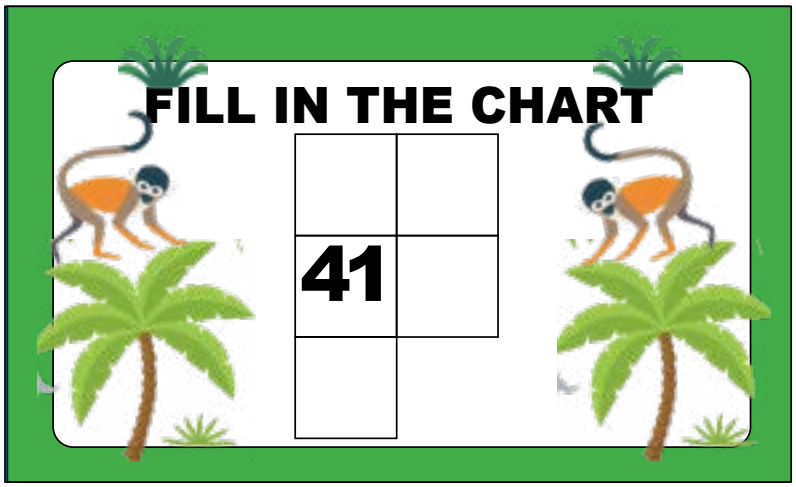

FILL IN THE CHART

13	

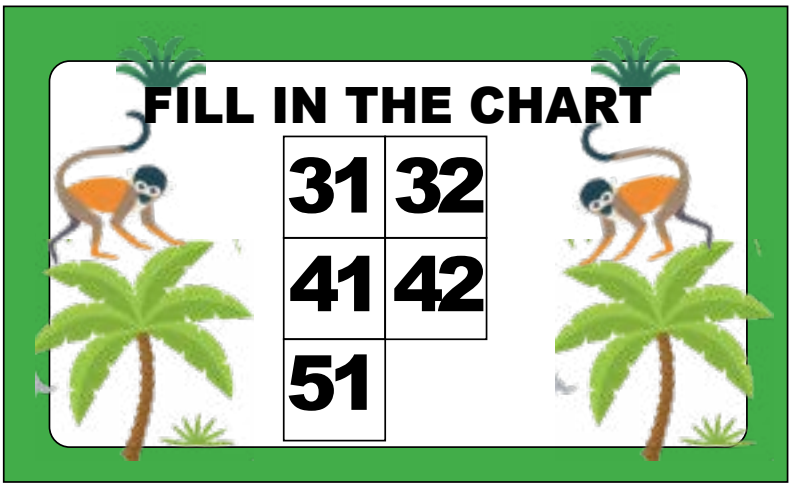

FILL IN THE CHART

3	4
13	14
23	

Finding more and less flashcard

Finding more and less flashcard

FILL IN THE CHART

33	

FILL IN THE CHART

23	24
33	34
43	

FILL IN THE CHART

59	

FILL IN THE CHART

49	50
59	60
69	

FILL IN THE CHART

76	

FILL IN THE CHART

66	67
76	77
86	

Finding more and less flashcard

FILL IN THE CHART

51	

FILL IN THE CHART

41	42
51	52
61	

FILL IN THE CHART

41	

FILL IN THE CHART

31	32
41	42
51	

FILL IN THE CHART

34	

FILL IN THE CHART

24	25
34	35
44	

Finding more and less flashcard

FILL IN THE CHART

25	

FILL IN THE CHART

15	16
25	26
35	

FILL IN THE CHART

34	

FILL IN THE CHART

24	25
34	35
44	

FILL IN THE CHART

79	

FILL IN THE CHART

69	70
79	80
89	

Finding more and less flashcard

FILL IN THE CHART

51	

FILL IN THE CHART

41	42
51	52
61	

FILL IN THE CHART

53	

FILL IN THE CHART

43	44
53	54
63	

FILL IN THE CHART

89	

FILL IN THE CHART

79	80
89	90
99	

Finding more and less flashcard

FILL IN THE CHART

46	

FILL IN THE CHART

36	37
46	47
56	

FILL IN THE CHART

68	

FILL IN THE CHART

58	59
68	69
78	

FILL IN THE CHART

88	

FILL IN THE CHART

78	79
88	89
98	

Finding more and less flashcard

FILL IN THE CHART

31	

FILL IN THE CHART

21	22
31	32
41	

FILL IN THE CHART

22	

FILL IN THE CHART

12	13
22	23
32	

FILL IN THE CHART

87	

FILL IN THE CHART

77	78
87	88
97	

Finding more and less flashcard

FILL IN THE CHART

14	

FILL IN THE CHART

4	5
14	15
24	

FILL IN THE CHART

21	

FILL IN THE CHART

11	12
21	22
31	

FILL IN THE CHART

79	

FILL IN THE CHART

69	70
79	80
89	

Finding more and less flashcard

FILL IN THE CHART

11	

FILL IN THE CHART

1	2
11	12
21	

FILL IN THE CHART

54	

FILL IN THE CHART

44	45
54	55
64	

FILL IN THE CHART

36	

FILL IN THE CHART

26	27
36	37
46	

Finding more and less flashcard

FILL IN THE CHART

87	

FILL IN THE CHART

77	78
87	88
97	

FILL IN THE CHART

65	

FILL IN THE CHART

55	56
65	66
75	

FILL IN THE CHART

51	

FILL IN THE CHART

41	42
51	52
61	

Finding more and less flashcard

FILL IN THE CHART

56	

FILL IN THE CHART

46	47
56	57
66	

FILL IN THE CHART

23	

FILL IN THE CHART

13	14
23	24
33	

FILL IN THE CHART

17	

FILL IN THE CHART

7	8
17	18
27	

Finding more and less flashcard

FILL IN THE CHART

87	

FILL IN THE CHART

77	78
87	88
97	

FILL IN THE CHART

26	

FILL IN THE CHART

16	17
26	27
36	

FILL IN THE CHART

17	

FILL IN THE CHART

7	8
17	18
27	

Finding more and less flashcard

FILL IN THE CHART

56	

FILL IN THE CHART

46	47
56	57
66	

FILL IN THE CHART

19	

FILL IN THE CHART

9	10
19	20
29	

FILL IN THE CHART

55	

FILL IN THE CHART

45	46
55	56
65	

Finding more and less flashcard

FILL IN THE CHART

43	

FILL IN THE CHART

33	34
43	44
53	

FILL IN THE CHART

32	

FILL IN THE CHART

22	23
32	33
42	

FILL IN THE CHART

59	

FILL IN THE CHART

49	50
59	60
69	

Finding more and less flashcard

FILL IN THE CHART

13	

FILL IN THE CHART

3	4
13	14
23	

FILL IN THE CHART

34	

FILL IN THE CHART

24	25
34	35
44	

FILL IN THE CHART

76	

FILL IN THE CHART

66	67
76	77
86	

Finding more and less flashcard

FILL IN THE CHART

51	

FILL IN THE CHART

41	42
51	52
61	

FILL IN THE CHART

78	

FILL IN THE CHART

68	69
78	79
88	

FILL IN THE CHART

89	

FILL IN THE CHART

79	80
89	90
99	

Finding more and less flashcard

FILL IN THE CHART

32	

FILL IN THE CHART

22	23
32	33
42	

FILL IN THE CHART

29	

FILL IN THE CHART

19	20
29	30
39	

FILL IN THE CHART

54	

FILL IN THE CHART

44	45
54	55
64	

Finding more and less flashcard

FILL IN THE CHART

21	

FILL IN THE CHART

11	12
21	22
31	

FILL IN THE CHART

76	

FILL IN THE CHART

66	67
76	77
86	

FILL IN THE CHART

23	

FILL IN THE CHART

13	14
23	24
33	

Finding more and less flashcard

FILL IN THE CHART

72	

FILL IN THE CHART

62	63
72	73
82	

FILL IN THE CHART

56	

FILL IN THE CHART

46	47
56	57
66	

FILL IN THE CHART

33	

FILL IN THE CHART

23	24
33	34
43	